小1 さんすう

たしざん1

3つの かずの たしざん

月　　日　なまえ

3つの　かずの　たしざんを　しましょう。

① 1 ＋ 2 ＋ 1 ＝ □

② 2 ＋ 2 ＋ 3 ＝ □

③ 2 ＋ 4 ＋ 2 ＝ □

④ 1 ＋ 4 ＋ 2 ＝ □

⑤ 3 ＋ 3 ＋ 4 ＝ □

⑥ 7 ＋ 1 ＋ 2 ＝ □

⑦ 4 ＋ 1 ＋ 3 ＝ □

⑧ 4 ＋ 2 ＋ 3 ＝ □

⑨ 5 ＋ 3 ＋ 2 ＝ □

⑩ 7 ＋ 1 ＋ 1 ＝ □

⑪ 6 ＋ 1 ＋ 2 ＝ □

⑫ 3 ＋ 4 ＋ 2 ＝ □

⑬ 4 ＋ 4 ＋ 1 ＝ □

⑭ 3 ＋ 5 ＋ 1 ＝ □

© おうち学習キッズ
https://ouchigakushu.com/
このプリントは「おうち学習キッズ」で無料ダウンロードできます。