小1 さんすう

たしざん3

3つの かずの たしざん

月　　日　なまえ

3つの　かずの　たしざんを　しましょう。

① 1 ＋ 8 ＋ 1 ＝ □

② 6 ＋ 2 ＋ 2 ＝ □

③ 4 ＋ 4 ＋ 2 ＝ □

④ 5 ＋ 2 ＋ 3 ＝ □

⑤ 6 ＋ 4 ＋ 2 ＝ □

⑥ 2 ＋ 8 ＋ 2 ＝ □

⑦ 3 ＋ 7 ＋ 8 ＝ □

⑧ 5 ＋ 5 ＋ 4 ＝ □

⑨ 1 ＋ 9 ＋ 7 ＝ □

⑩ 4 ＋ 6 ＋ 6 ＝ □

⑪ 2 ＋ 5 ＋ 8 ＝ □

⑫ 2 ＋ 7 ＋ 8 ＝ □

⑬ 7 ＋ 8 ＋ 3 ＝ □

⑭ 5 ＋ 7 ＋ 5 ＝ □

© おうち学習キッズ
https://ouchigakushu.com/
このプリントは「おうち学習キッズ」で無料ダウンロードできます。