小３
算数

# 分数の大きさ２

小学３年生

月　　日　なまえ

色のついたところは、もとの大きさの何分の何ですか。

(1)

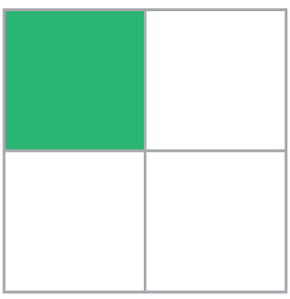

(　　)

(2)

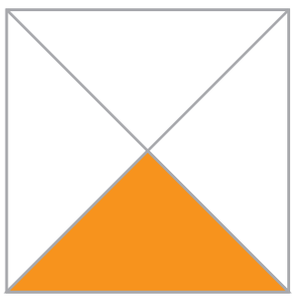

(　　)

(3)

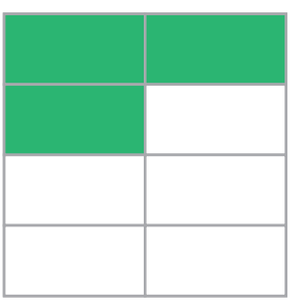

(　　)

(4)

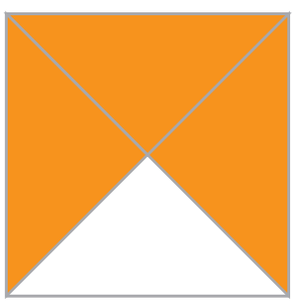

(　　)

(5)

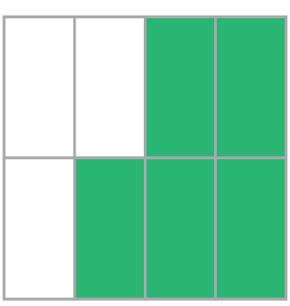

(　　)

(6)

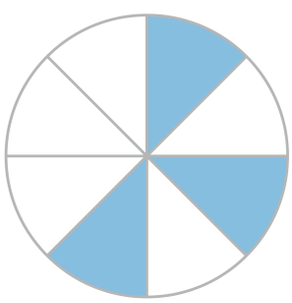

(　　)

(7)

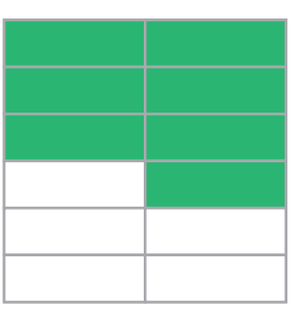

(　　)

(8)

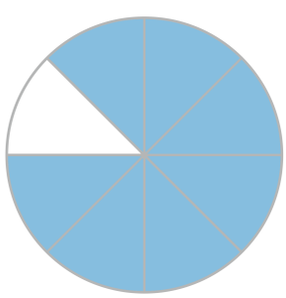

(　　)

このプリントは「おうち学習キッズ」で無料ダウンロードできます。

© おうち学習キッズ
https://ouchigakushu.com/