
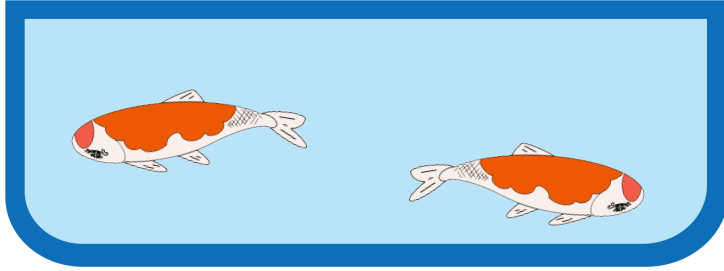




① ふえると いくつ?



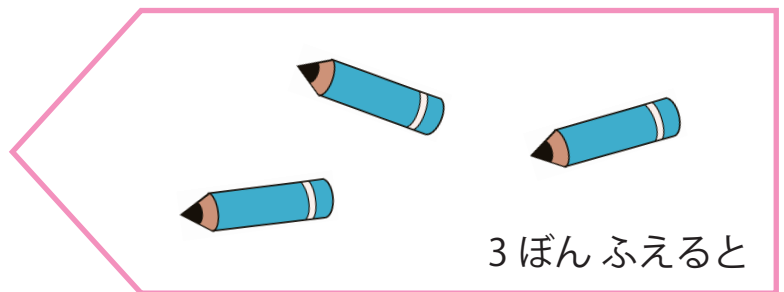

しき 2 + 1 = 3
たす は

② ふえると いくつ?



しき 2 + 2 = 4
たす は

③ ふえると いくつ?



しき 3 + 3 = 6
たす は

