小１ さんすう

ふえるといくつ４

月　　日　なまえ

①

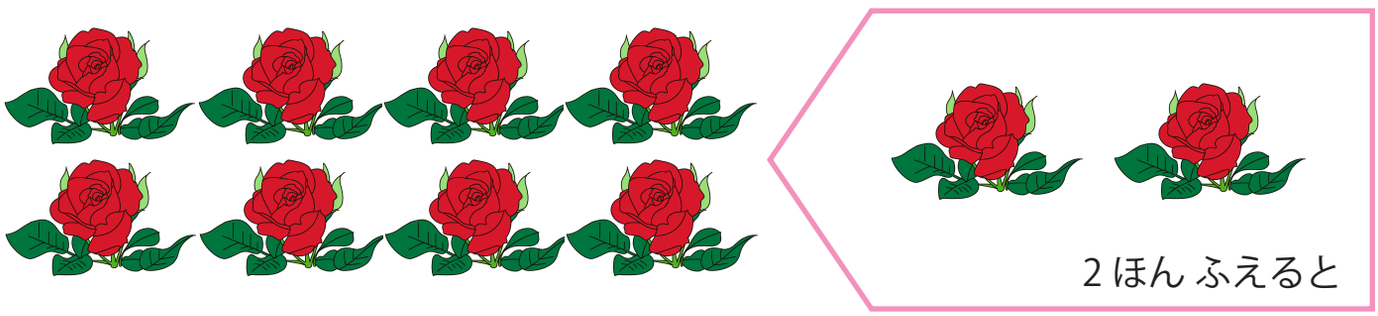

ふえると　いくつ？

しき　8 ＋ 2 ＝ 10

たす　は

②

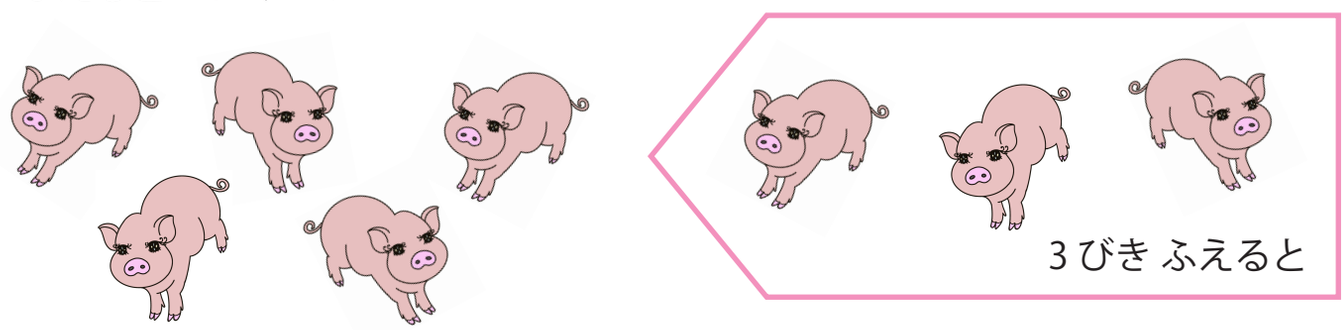

ふえると　いくつ？

しき　5 ＋ 3 ＝ 8

たす　は

③

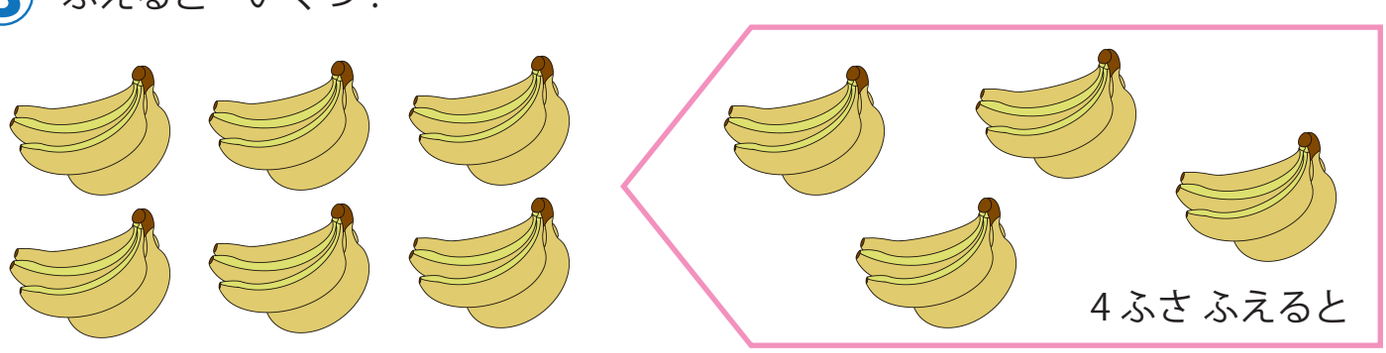

ふえると　いくつ？

しき　6 ＋ 4 ＝ 10

たす　は

このプリントは「おうち学習キッズ」で無料ダウンロードできます。

© おうち学習キッズ
https://ouchigakushu.com/